Policz elementy w zbiorach i napisz równanie

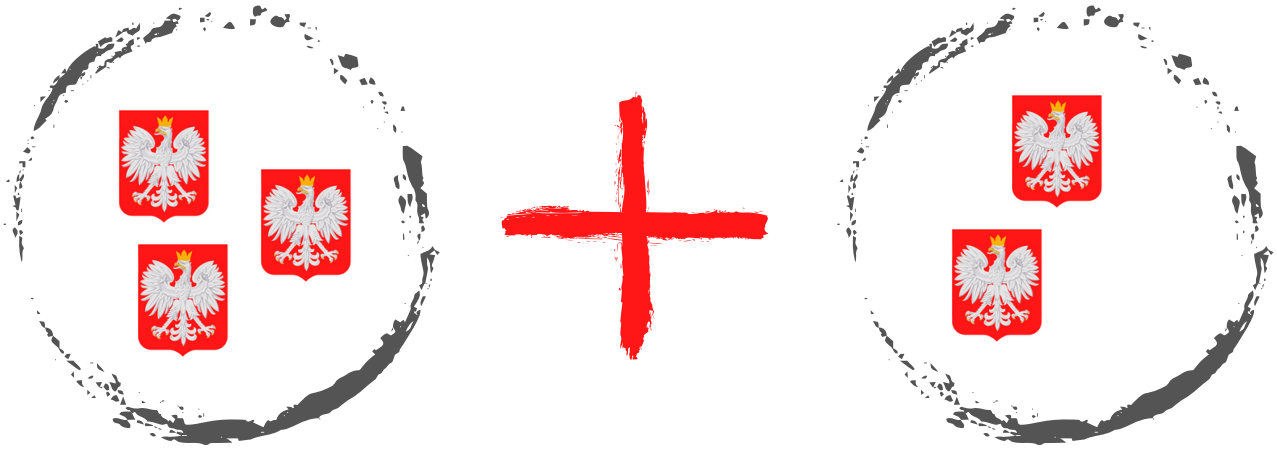

__ + __ = __

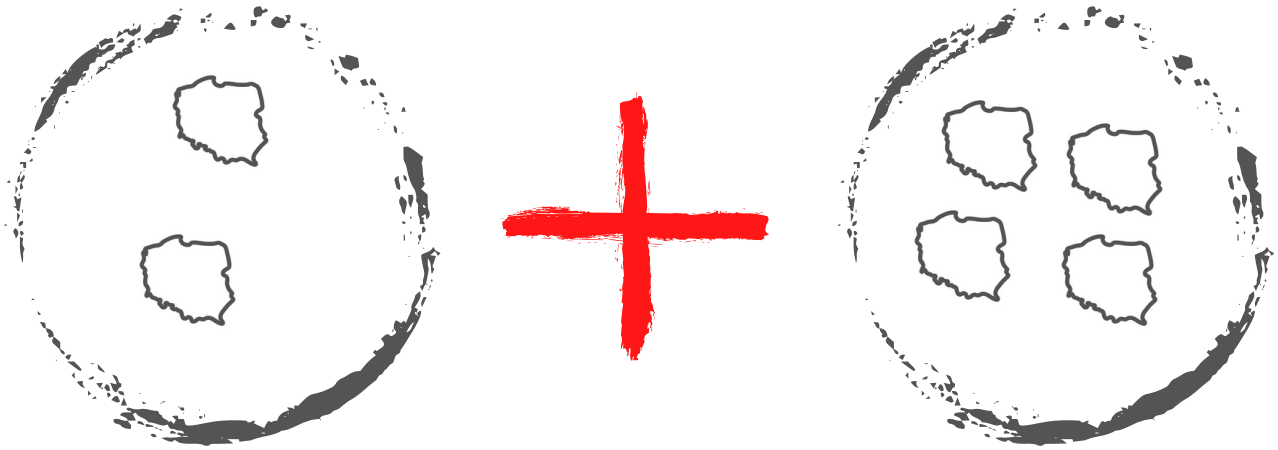

__ + __ = __

Policz elementy w zbiorach i napisz równanie

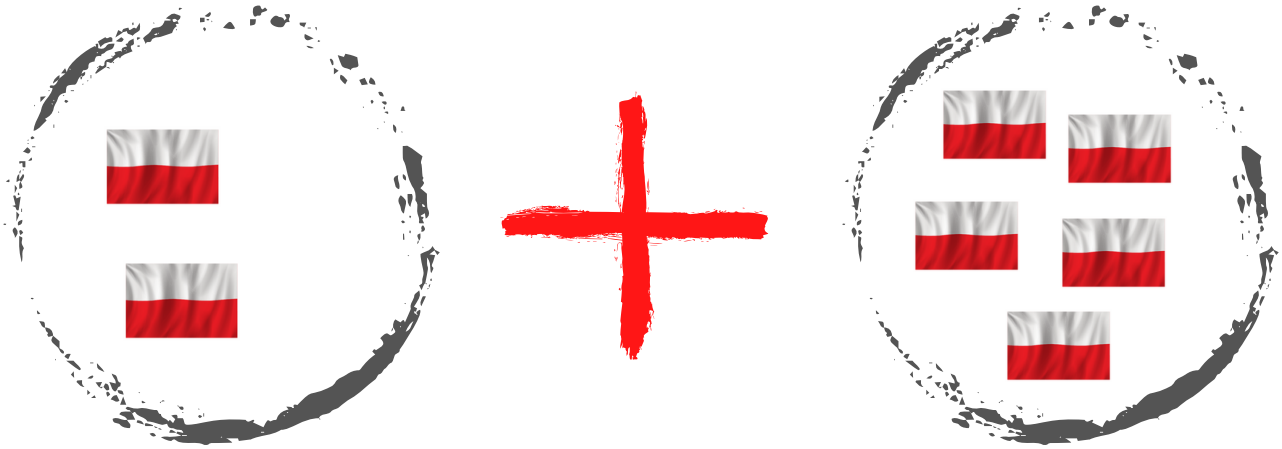

__ + __ = __

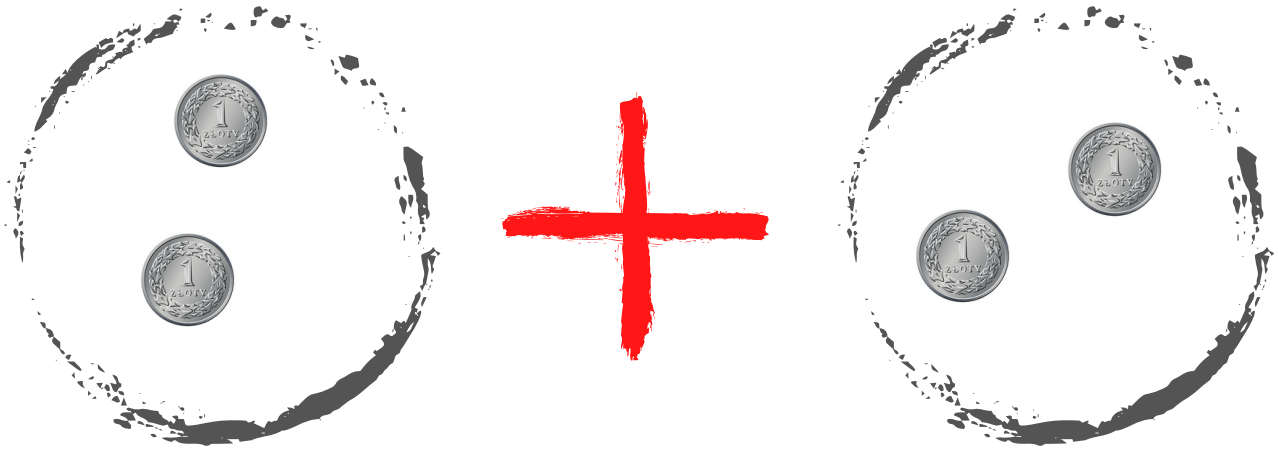

__ + __ = __

Policz elementy w zbiorach i napisz równanie

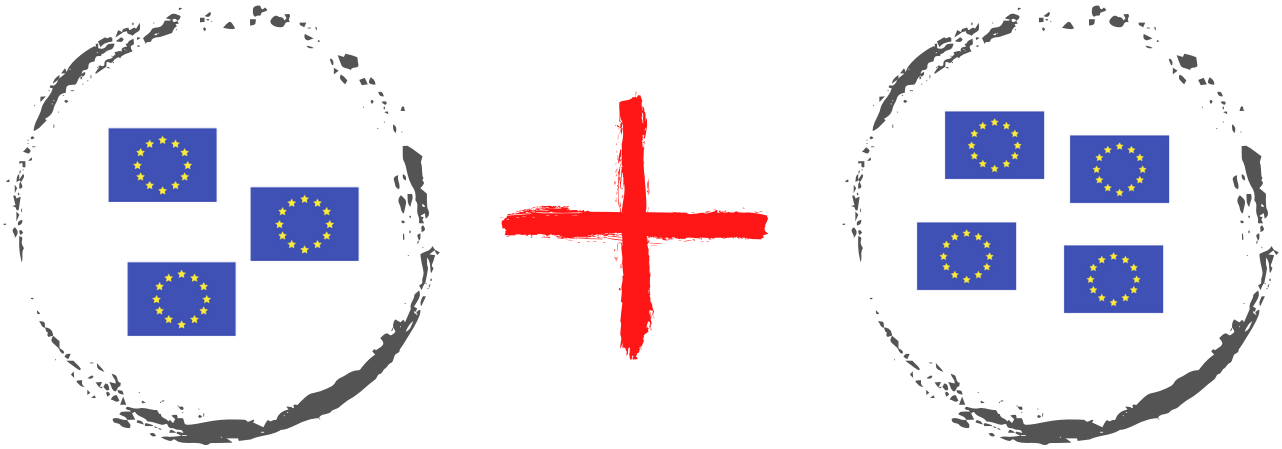

__ + __ = __

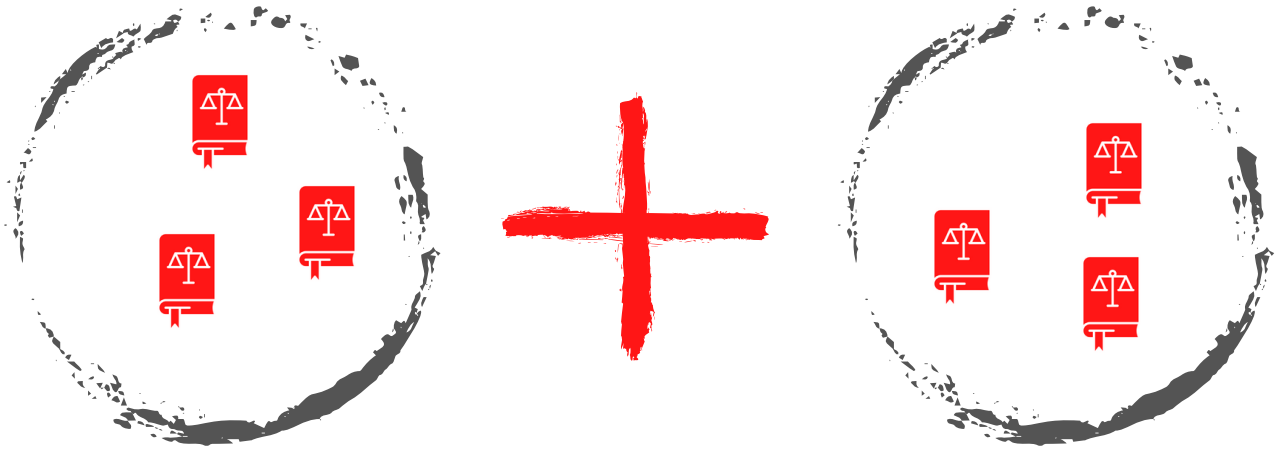

__ + __ = __